Who Were the Ancient Greeks?

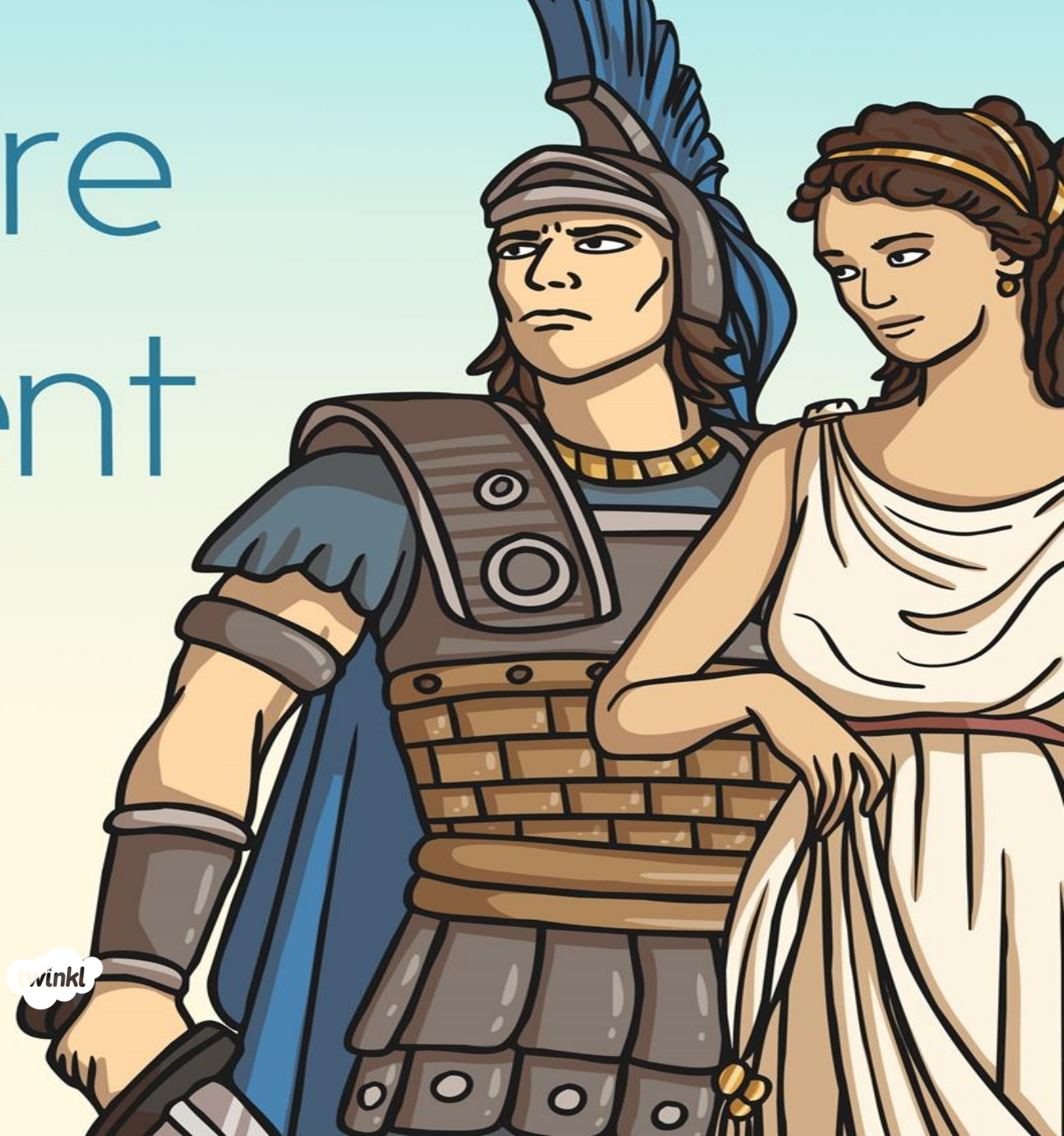

- How and why empires grow
- Chronology of events in Ancient Greece

Success Criteria

- I can show how an empire changed and grew
- I can say why an empire grew
- I understand how a timeline works
- I can put events on a timeline

twinkl.co.uk

Key Vocabulary

Chronology

Empire

Timeline

BC / AD

Locate/location

Country

City state

Map

twinkl.co.uk

Look at this map. Where is the UK? Where is Greece?

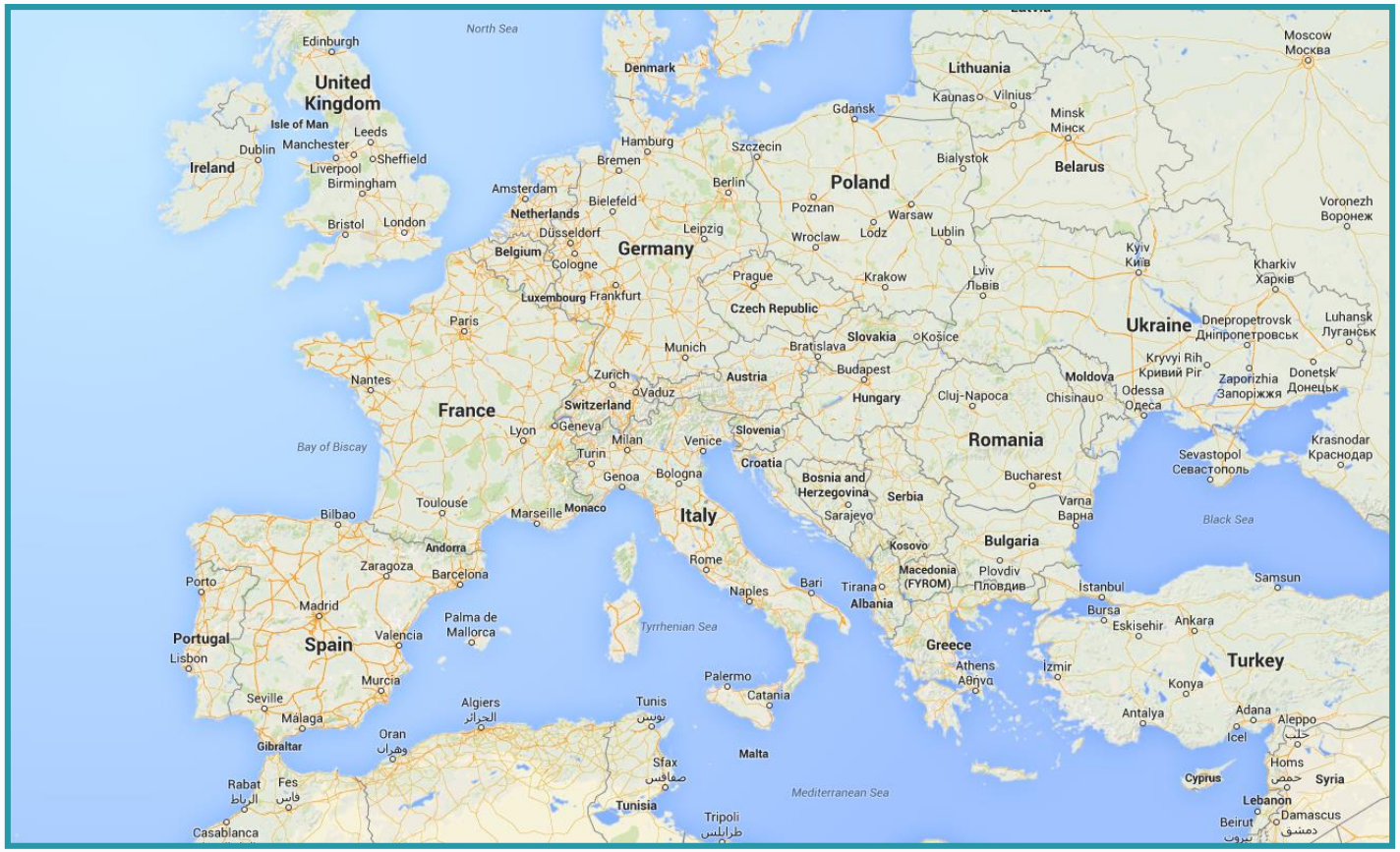

Photo courtesy of Map data ©2014 Basarsoft, GeoBasis-DE/BKG (©2009), Google, Mapa Gisarel, ORION-ME, basado en BCN IGN España

twinkl.co.uk

Greece

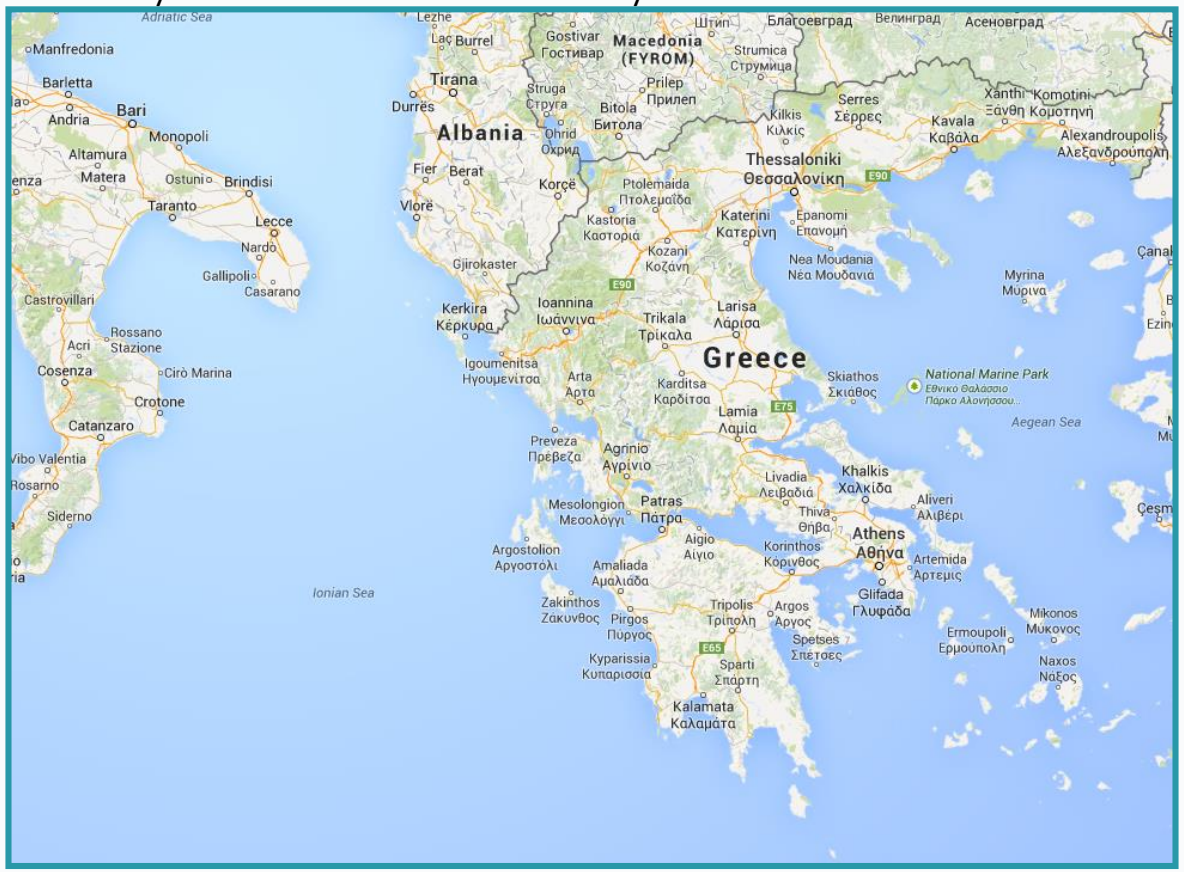

Can you see the “heel” of Italy? It is to the East of that.

Photo courtesy of Map data ©2014 Basarsoft, Google, Map GISarel, ORION-ME

twinkl.co.uk

Ancient Greece

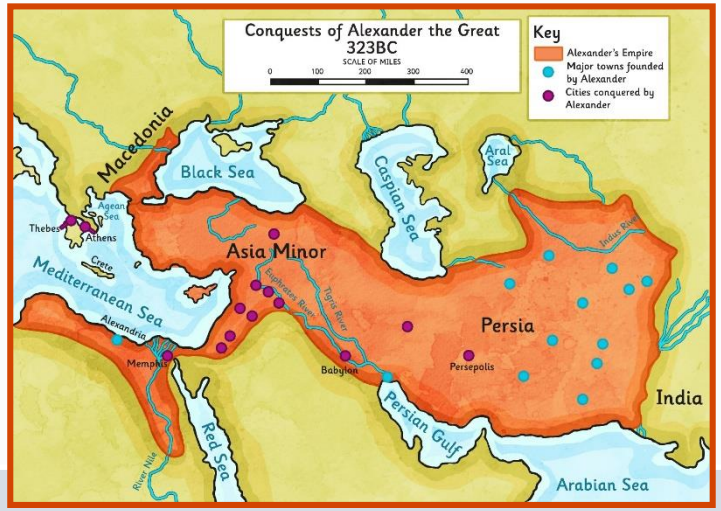

Click on the link to see a narrated animation of the change of the Empire!

There is lots of talking about dates and cities/countries-don't worry about this, it is more a VISUAL for you to see how the empire grew.

https://www.the-map-as-history.com/Ancient-Greece-Hellenistic-world/Territorial-evolution

twinkl.co.uk

After the video

- How did empires grow?
- Why did they want to grow?

twinkl.co.uk

After the video

How did empires grow?

Why did they want to grow?

- Wanted more trade/supplies
- Wanted more land to live and grow crops
- Power

Did you notice when the empire was first growing, it was always places/countries by the sea? Why do you think that is?

twinkl.co.uk

TASK 1: Colour in the Greek Empire

Colour in (and label) the map showing the Greek empire at its biggest stage. (Alexander the Great)

Label the empires and countries as they were in 323 BC. (next slide)

Challenge: Use an atlas or online maps to write the names of the countries as they are now known.

(If you can't print, just discuss these activities ☺)

twinkl.co.uk

Alexander the Great Map

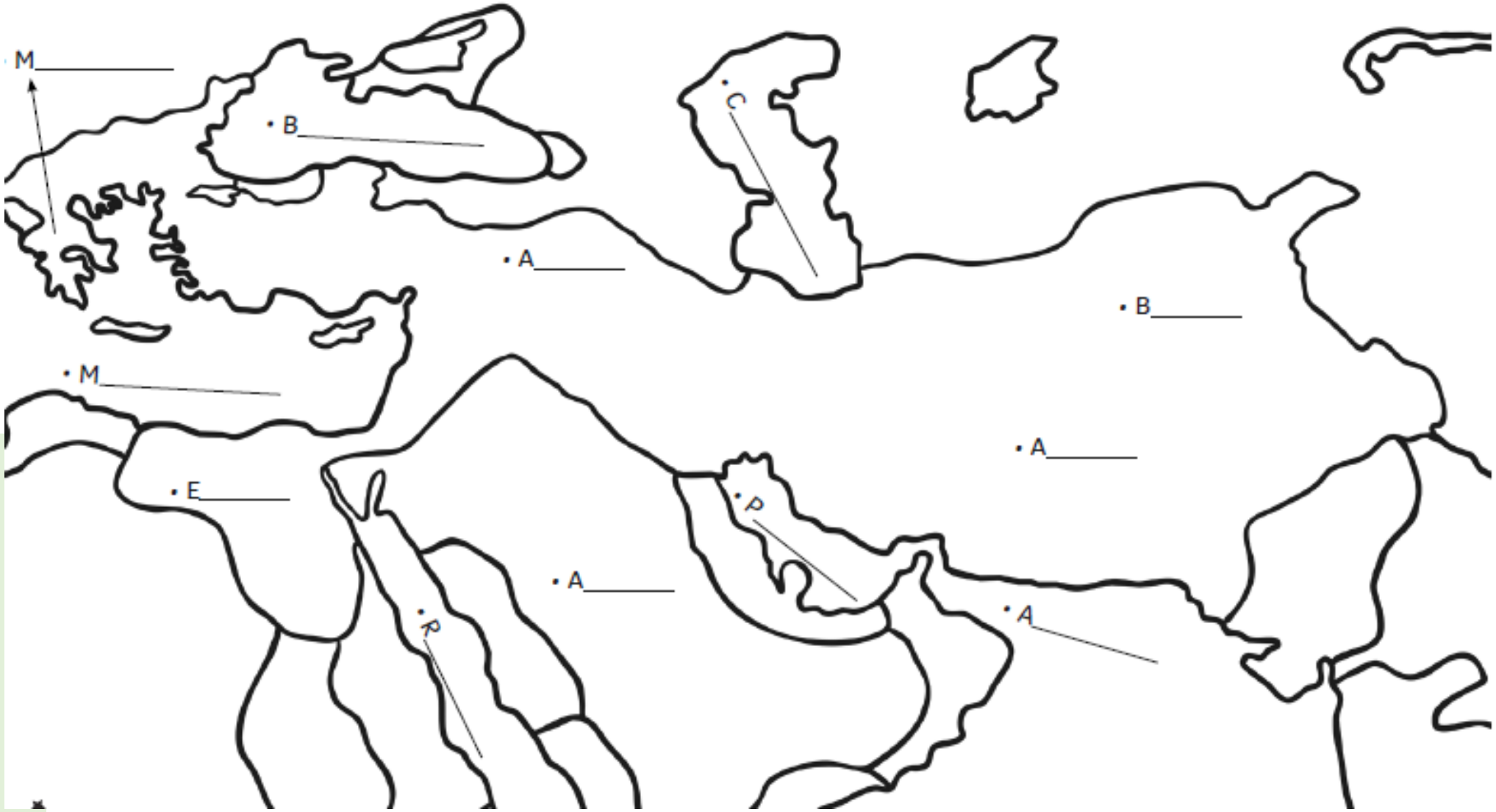

On the map, label the following seas and colour them in lightly, in blue:

- Mediterranean Sea
- Black Sea
- Caspian Sea
- Persian Gulf
- Arabian Sea
- Red Sea

Label the following places on the map:

- Ariana
- Arabia
- Egypt
- Armenia
- Bactria
- Macedonia

twinkl.co.uk

Answers

Alexander the Great Map Answers

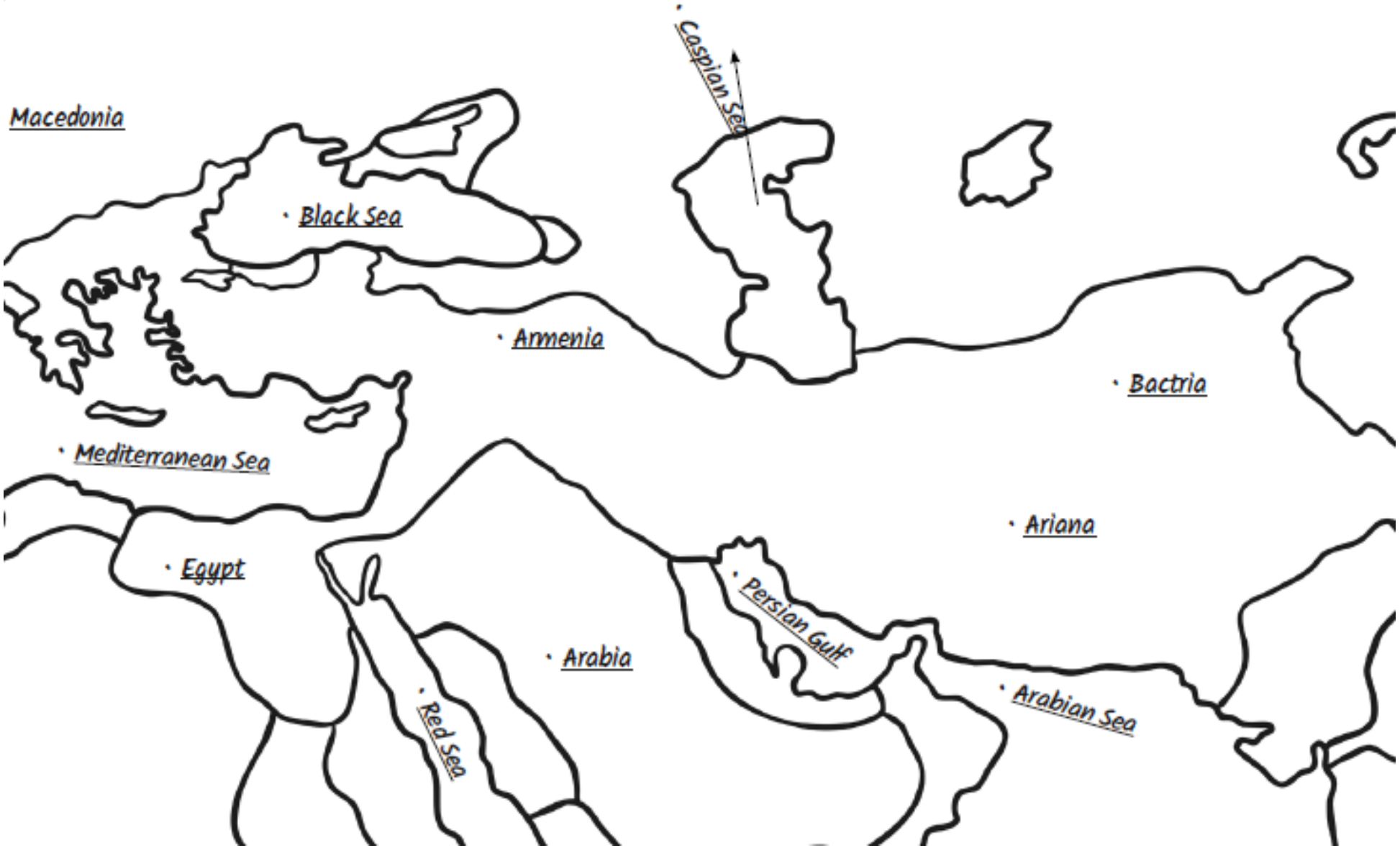

twinkl.co.uk

TASK 2: Can you order the timeline cards correctly? Think carefully about BC dates!

339 BC

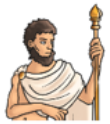

King Phillip II takes control of Greece.

460 BC

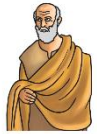

Hippocrates 'Father of Medicine' is born in Kos.

776 BC

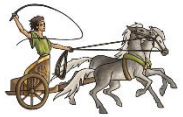

First Olympic games are held.

146 BC

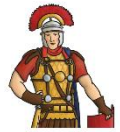

Greece falls under the Roman Empire.

508 BC

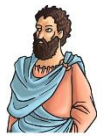

Male citizens of Athens are allowed to vote.

472 BC

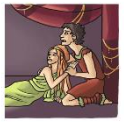

Greek theatres become popular in Athens.

432 BC

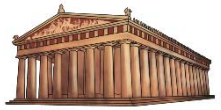

The Parthenon is finished in Athens.

336 BC

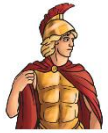

Alexander the great takes control of Greece.

700 BC

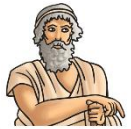

Homer writes the Odysseys and Iliad poems.

650 BC

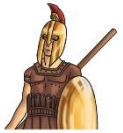

The Tyrant Kypselos takes over Corinth.

500 BC

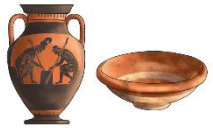

The 'Classical Period' starts.

twinkl.co.uk

Ancient Greece Timeline Ordering

508BC

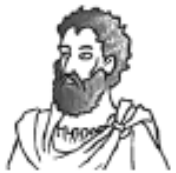

Male citizens of Athens are allowed to vote.

339BC

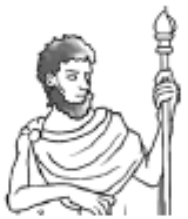

King Phillip II takes control of Greece.

650BC

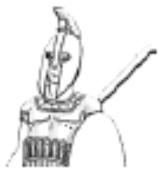

The tyrant Kypselos takes over Corinth.

776BC

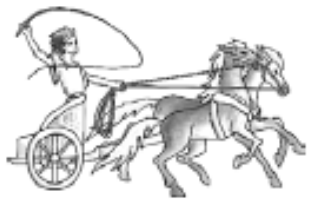

First Olympic Games are held.

460BC

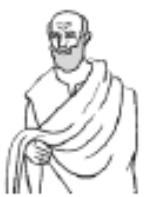

Hippocrates 'Father of Medicine' is born in Kos.

500BC

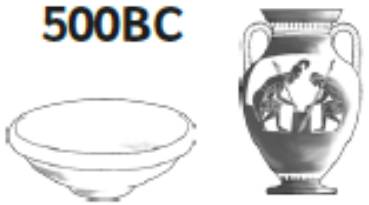

The 'Classical Period' starts.

336BC

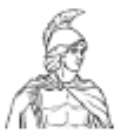

Alexander the Great takes control of Greece.

432BC

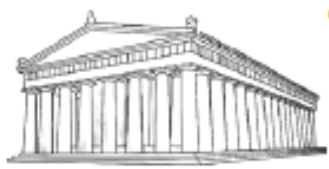

The Parthenon is finished in Athens.

472BC

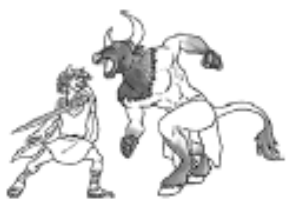

Greek theatre becomes popular in Athens.

146BC

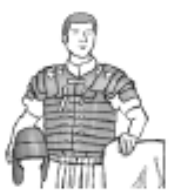

Greece falls under the Roman Empire.

700BC

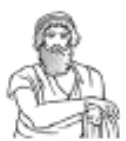

Homer writes the Odysseys and Iliad poems.

twinkl.co.uk

<u>Answers:</u> Can you order the timeline?

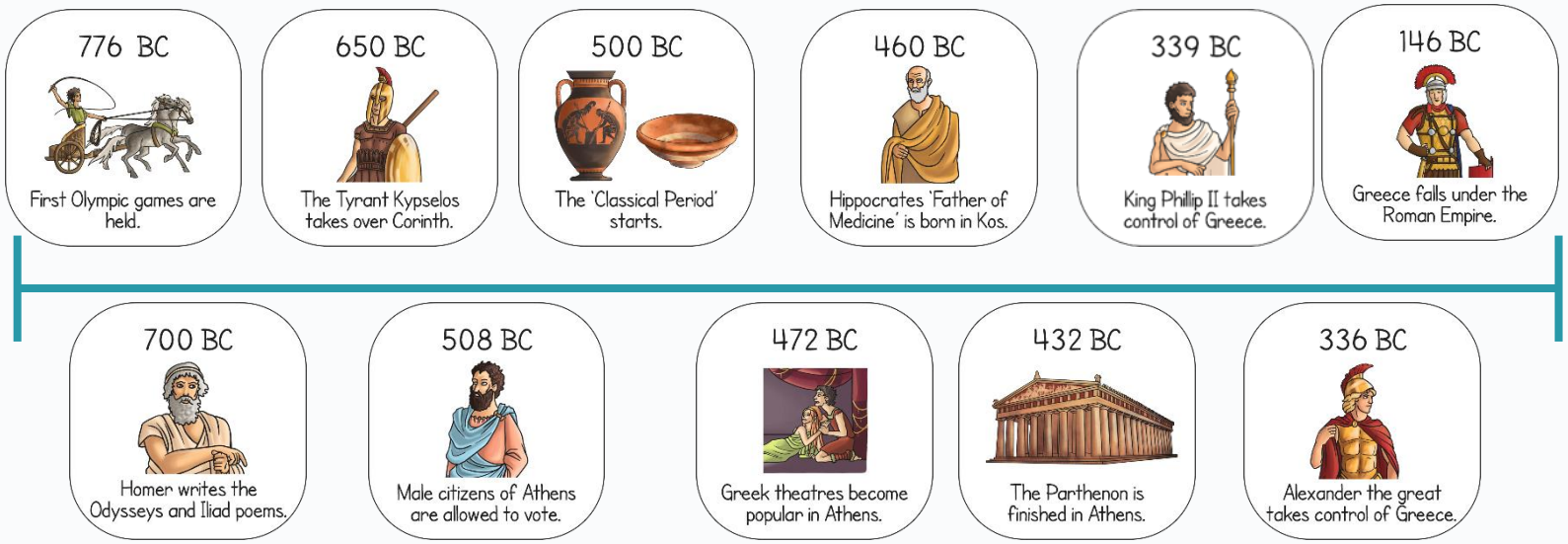

twinkl.co.uk